Dividing shapes into equal parts

Divide each shape into the number of equal parts shown.

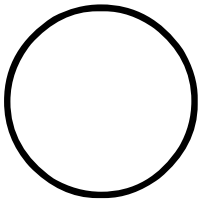

halves (2 parts)

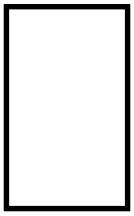

thirds (3 parts)

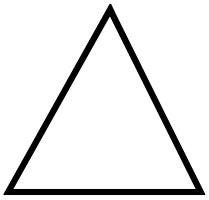

halves (2 parts)

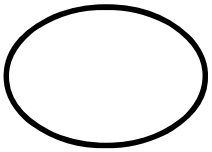

quarters (4 parts)

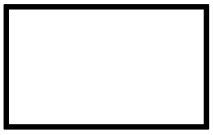

thirds (3 parts)

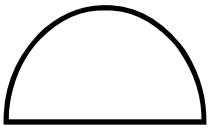

halves (2 parts)

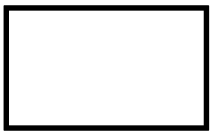

quarters (4 parts)

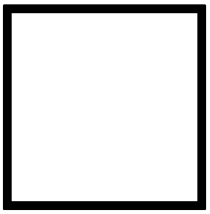

halves (2 parts)