Identifying Fractions

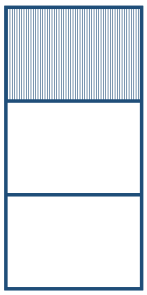

Choose the correct fraction represented in shape.

$\frac{1}{3}$

$\frac{1}{2}$

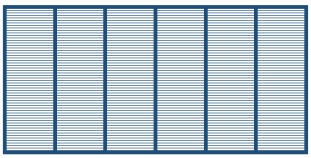

$\frac{5}{5}$

$\frac{6}{6}$

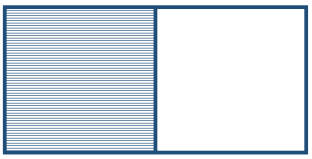

$\frac{1}{3}$

$\frac{1}{2}$

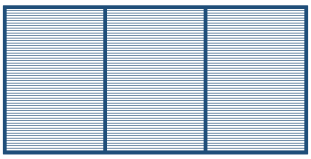

$\frac{2}{3}$

$\frac{3}{3}$

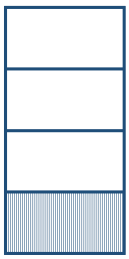

$\frac{2}{4}$

$\frac{1}{4}$

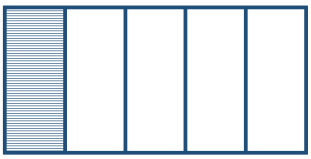

$\frac{3}{4}$

$\frac{1}{5}$

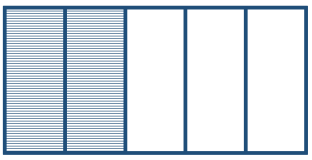

$\frac{2}{5}$

$\frac{2}{4}$

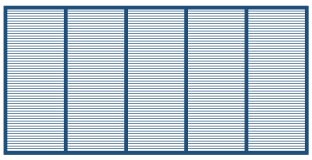

$\frac{5}{5}$

$\frac{4}{5}$

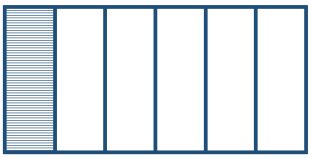

$\frac{1}{6}$

$\frac{1}{5}$

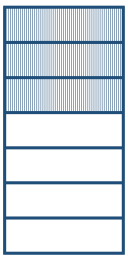

$\frac{3}{6}$

$\frac{3}{7}$