Identifying Fractions

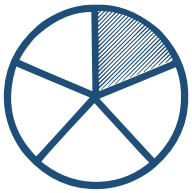

Choose the correct fraction represented in shape.

$\frac{2}{5}$

$\frac{1}{5}$

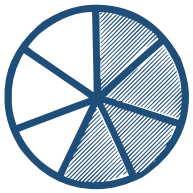

$\frac{4}{7}$

$\frac{3}{7}$

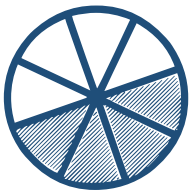

$\frac{3}{7}$

$\frac{4}{8}$

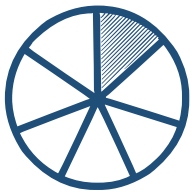

$\frac{1}{7}$

$\frac{2}{7}$

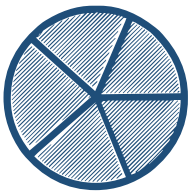

$\frac{5}{5}$

$\frac{4}{4}$

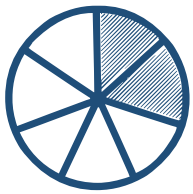

$\frac{3}{7}$

$\frac{2}{7}$

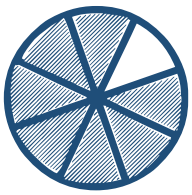

$\frac{7}{8}$

$\frac{5}{8}$

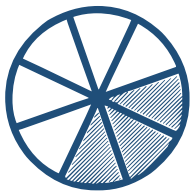

$\frac{4}{8}$

$\frac{3}{8}$

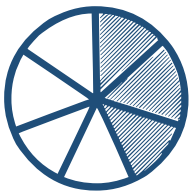

$\frac{3}{7}$

$\frac{4}{7}$

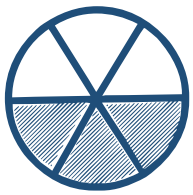

$\frac{2}{6}$

$\frac{3}{6}$