Fractions: Understanding the improper fractions

Write the improper fraction that corresponds to shaded region.

	Graphical Representation	improper Fraction
a)	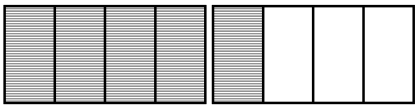	
b)	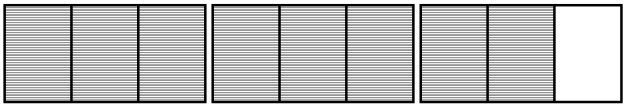	
c)	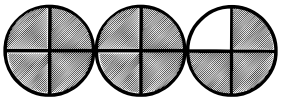	
d)	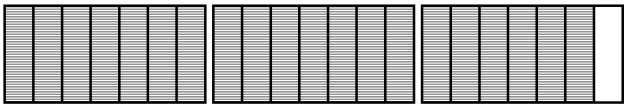	
e)	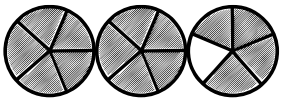	
f)	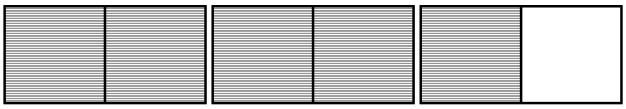	
g)	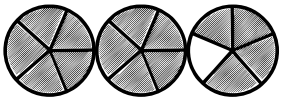	
h)	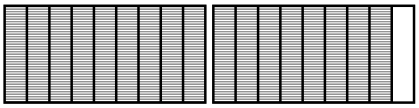	