Identifying Fractions

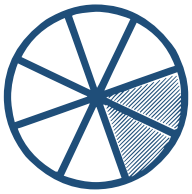

Choose the correct fraction represented in shape.

$\frac{2}{8}$

$\frac{3}{8}$

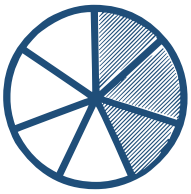

$\frac{2}{7}$

$\frac{3}{7}$

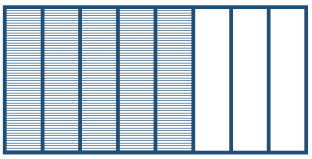

$\frac{3}{6}$

$\frac{5}{8}$

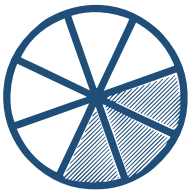

$\frac{3}{8}$

$\frac{4}{8}$

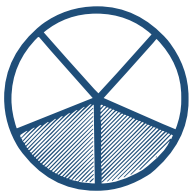

$\frac{2}{5}$

$\frac{1}{5}$

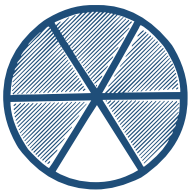

$\frac{4}{6}$

$\frac{5}{6}$

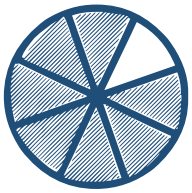

$\frac{7}{8}$

$\frac{6}{8}$

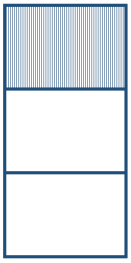

$\frac{1}{2}$

$\frac{1}{3}$

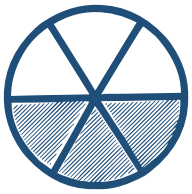

$\frac{2}{6}$

$\frac{3}{6}$

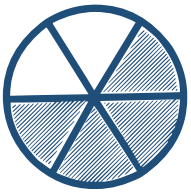

$\frac{4}{6}$

$\frac{3}{6}$