Fractions: Link between mixed numbers and improper fraction

Write mixed number and the improper fraction that shown in diagram.

	Graphical Representation	improper fractions	mixed Numbers	whole number and fraction
a)		$\frac{7}{3}$	$2\frac{1}{3}$	$2+\frac{1}{3}$
b)				
c)				
d)				
e)				
f)				
g)				
h)				