Identifying Fractions

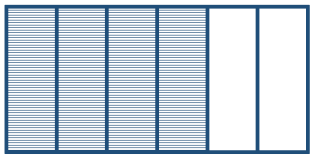

Choose the correct fraction represented in shape.

$\frac{1}{4}$

$\frac{2}{4}$

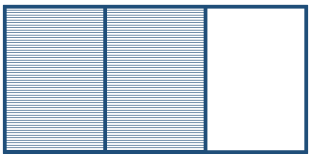

$\frac{1}{2}$

$\frac{2}{1}$

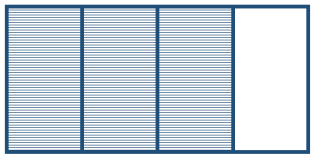

$\frac{1}{3}$

$\frac{2}{3}$

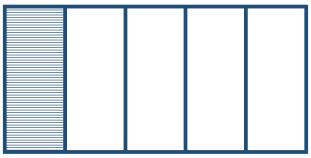

$\frac{2}{3}$

$\frac{3}{3}$

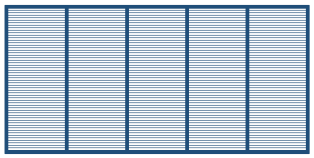

$\frac{2}{4}$

$\frac{1}{4}$

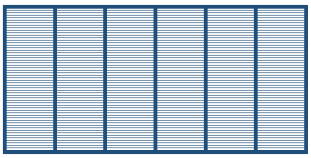

$\frac{3}{4}$

$\frac{2}{4}$

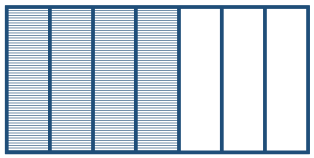

$\frac{3}{4}$

$\frac{2}{4}$

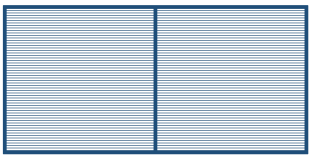

$\frac{1}{2}$

$\frac{2}{2}$

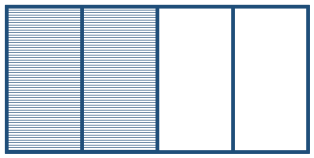

$\frac{1}{2}$

$\frac{3}{2}$

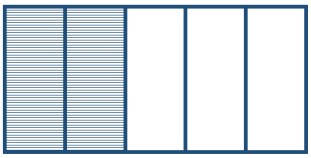

$\frac{1}{3}$

$\frac{2}{3}$